1

Identifying Tens & Ones Part 2

Episode #214

MATH MIGHTS

Extension Activities

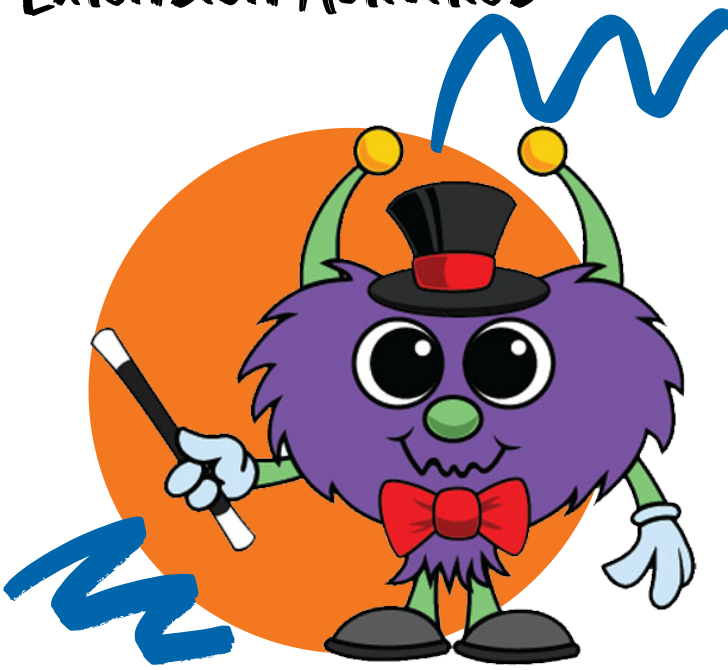

For more resources, visit:

SIS 4 TEACHERS
Strategic Intervention Solutions

mathmights.org

Name: _____

Directions: 1.) Count the blocks 2.) Show how many tens & one 3.) Write in addition sentence 4.) Write in the number

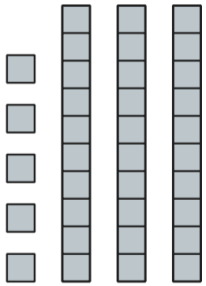

_____ tens and _____ ones

_____ + _____ = _____

Number:

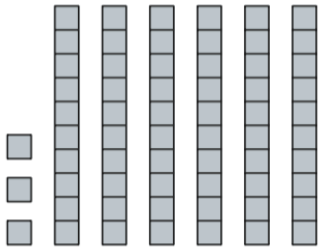

_____ tens and _____ ones

_____ + _____ = _____

Number:

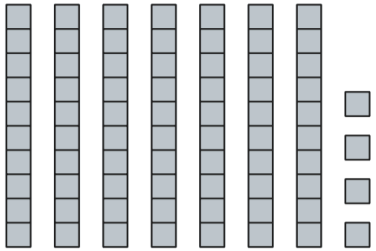

_____ tens and _____ ones

_____ + _____ = _____

Number:

Place Value Board

tens	ones

For more resources, visit:

mathmights.org

Connect with Us

@mathmights

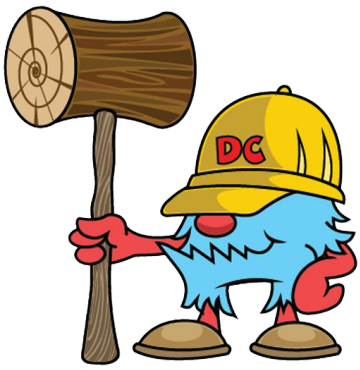

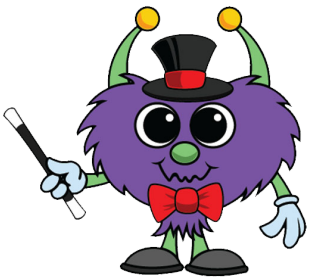

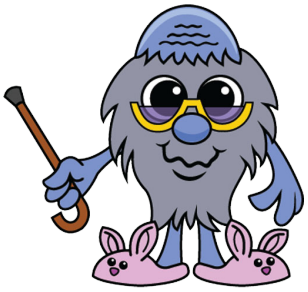

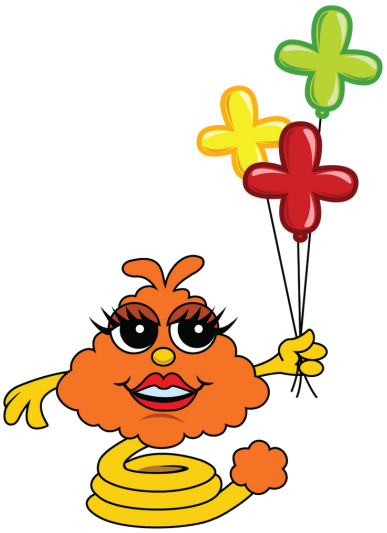