2

Subtracting on a Numberline

Episode #213

MATH MIGHTS

Extension Activities

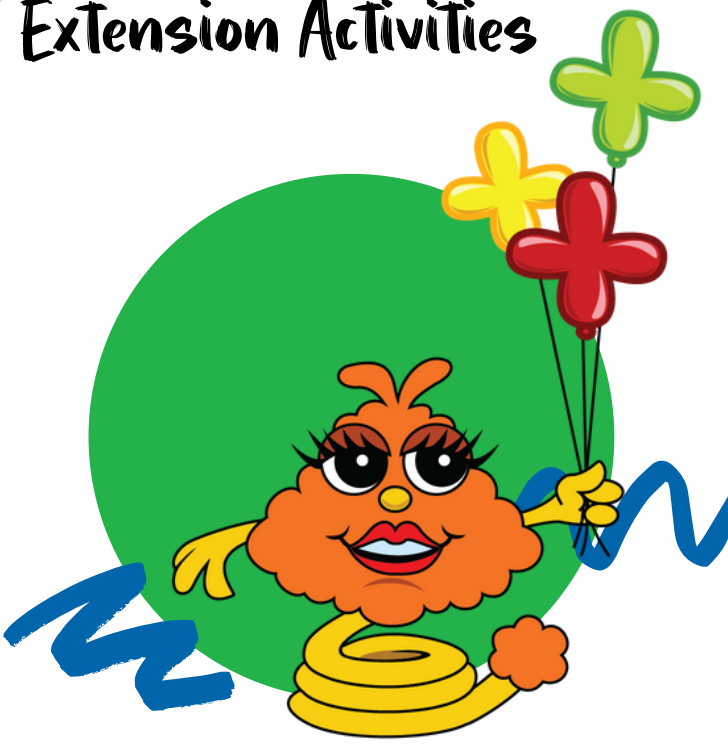

For more resources, visit:

SIS 4 TEACHERS
Strategic Intervention Solutions

mathmights.org

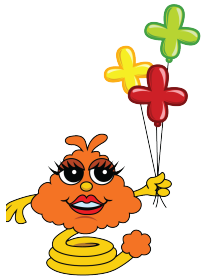

Name: _____

Directions: 1.) Circle the friendly numbers on the number line. 2.) Subtract by counting up or back using friendly number to find the distance

$$15 - 7 = \square$$

0 1 2 3 4 5 6 7 8 9 10 11 12 13 14 15 16 17 18 19 20 21 22 23 24 25 26 27 28 29 30 31 32 33 34 35

$$23 - 8 = \square$$

0 1 2 3 4 5 6 7 8 9 10 11 12 13 14 15 16 17 18 19 20 21 22 23 24 25 26 27 28 29 30 31 32 33 34 35

$$34 - 16 = \square$$

0 1 2 3 4 5 6 7 8 9 10 11 12 13 14 15 16 17 18 19 20 21 22 23 24 25 26 27 28 29 30 31 32 33 34 35

For more resources, visit:

mathmights.org

Connect with Us

@mathmights

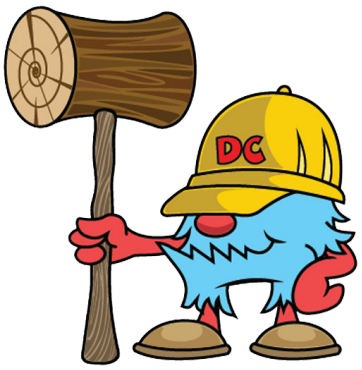

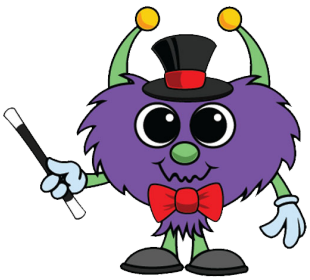

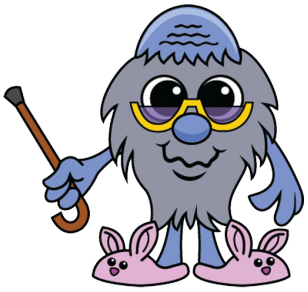

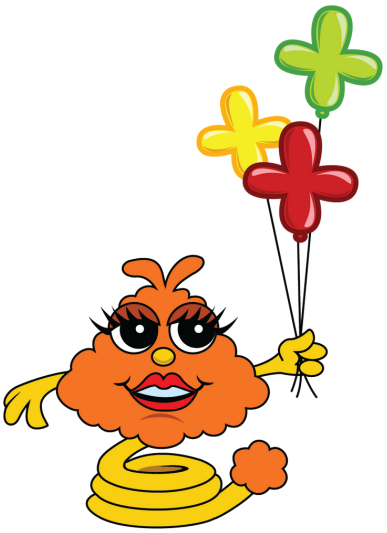