2

Compose Shapes

Episode #310

MATH MIGHTS

Extension Activities

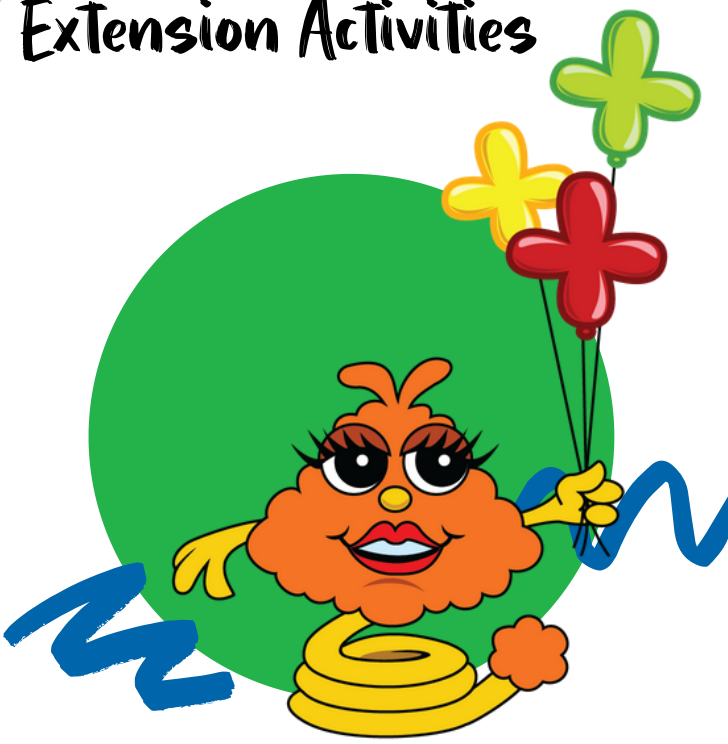

For more resources, visit:

SIS 4 TEACHERS
Strategic Intervention Solutions

mathmights.org

Describe The Shape

Directions: Fill in the blanks. (Example: The rectangle is made up of 3 squares.

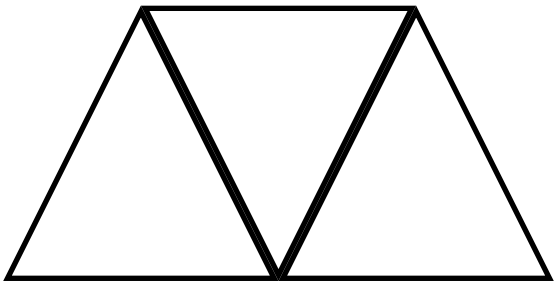

The _____ is made up of ____ _____.

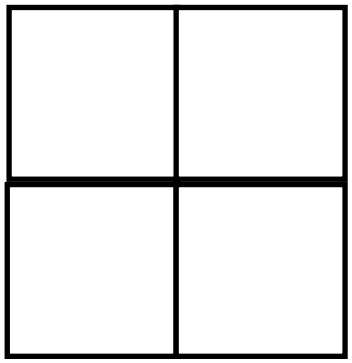

The _____ is made up of ____ _____.

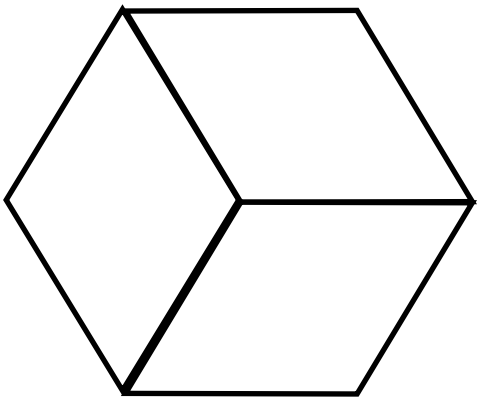

The _____ is made up of ____ _____.

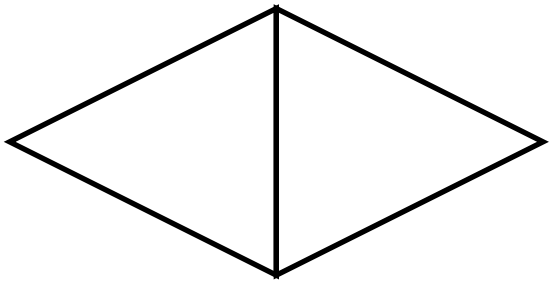

The _____ is made up of ____ _____.

For more resources, visit:

mathmights.org

Connect with Us

@mathmights

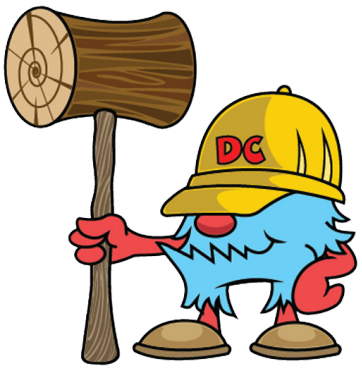

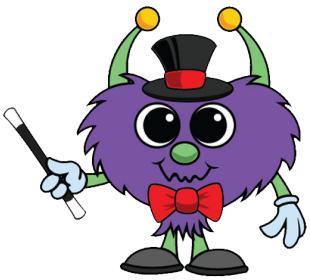

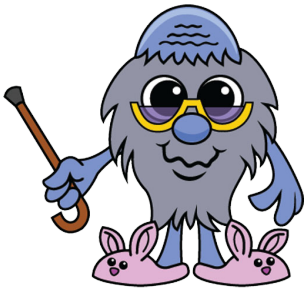

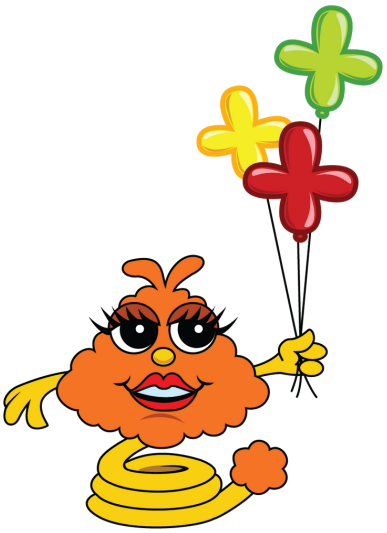