K

# Hidden Cubes

Episode #314

MATH MIGHTS!

Extension Activities

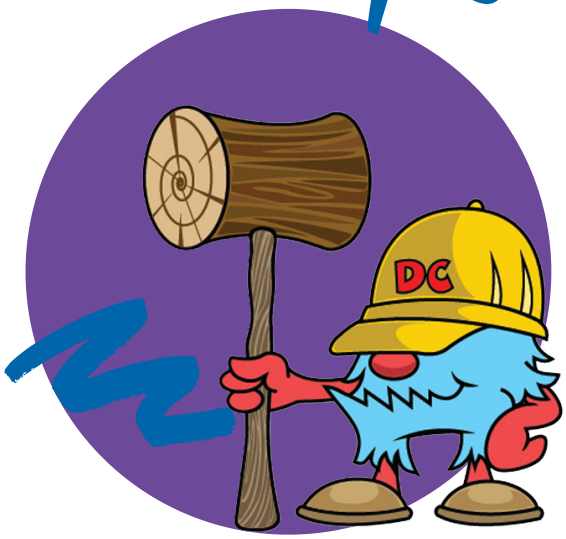


For more resources, visit:

SIS 4 TEACHERS
Strategic Intervention Solutions

mathmights.org

# Kids in The Tent

There are 10 friends going camping. Some of the friends are around the campfire and some of the friends are in the tent. Look at the pictures below and figure out how many friends are still in the tent. Fill in the number sentence to match.

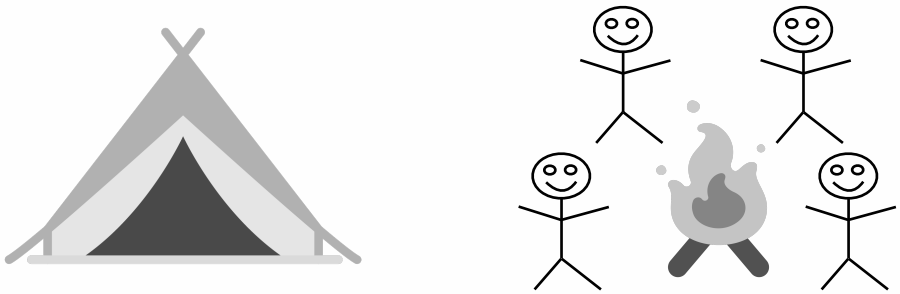

10 = ____ + ____

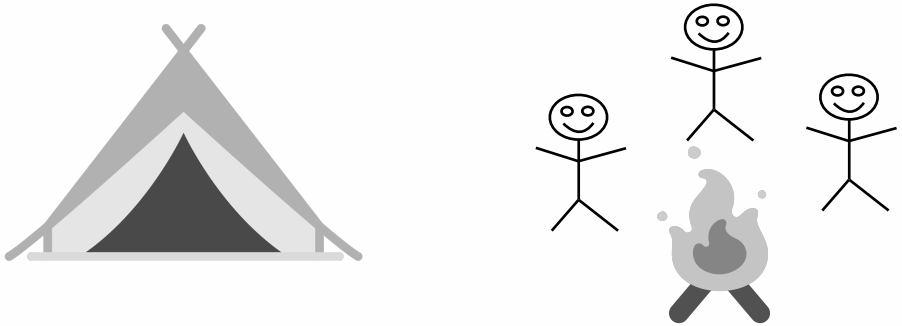

10 = ____ + ____

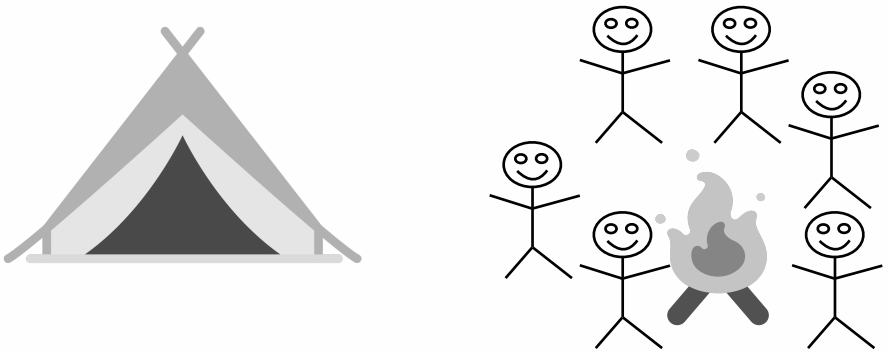

10 = ____ + ____

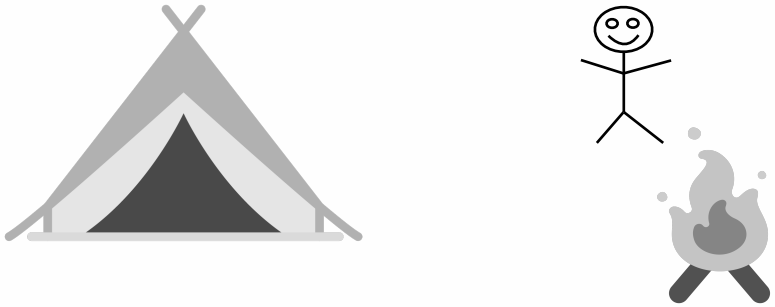

10 = ____ + ____

# For more resources, visit:

mathmights.org

## Connect with Us

@mathmights

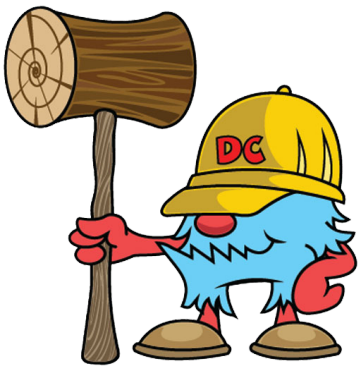


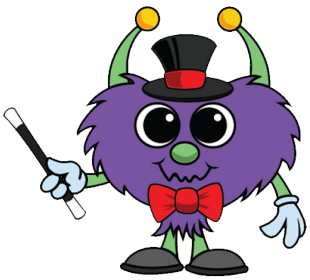

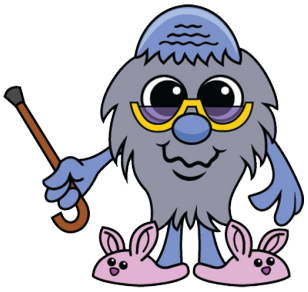

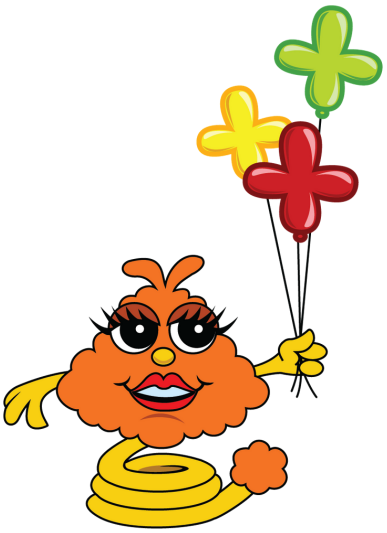