


1

Compare Lengths

Episode #311



Extension Activities

For more resources, visit:



SIS 4 TEACHERS
Strategic Intervention Solutions

mathmights.org

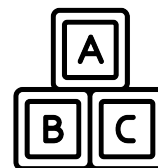

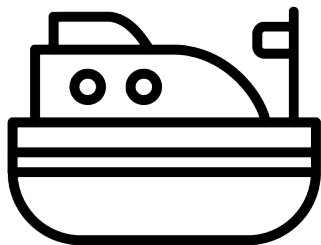


Compare the Length

Directions: Put the objects in order from shortest to longest. Label the shortest object 1, label the middle object 2, and label the longest object 3.



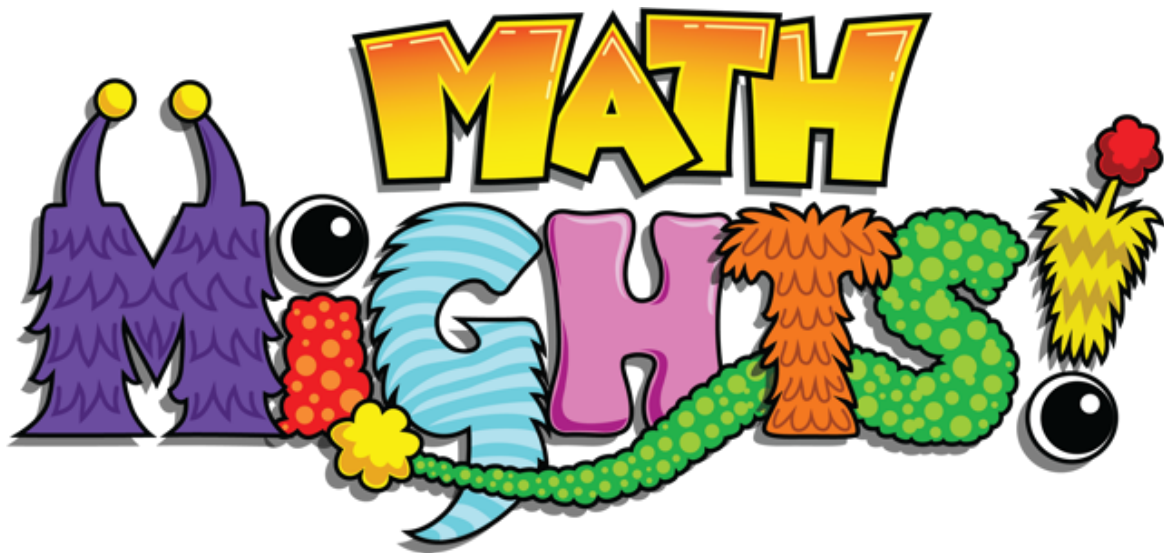
Directions: Compare the 3 objects below. Fill in the blanks to complete the sentence.



The _____ is taller than the _____ and _____.

For more resources, visit:

mathmights.org



Connect with Us

@mathmights

