K

Numbers 11-19 in Different Ways

Episode #403

MATH MIGHTS

Extension Activities

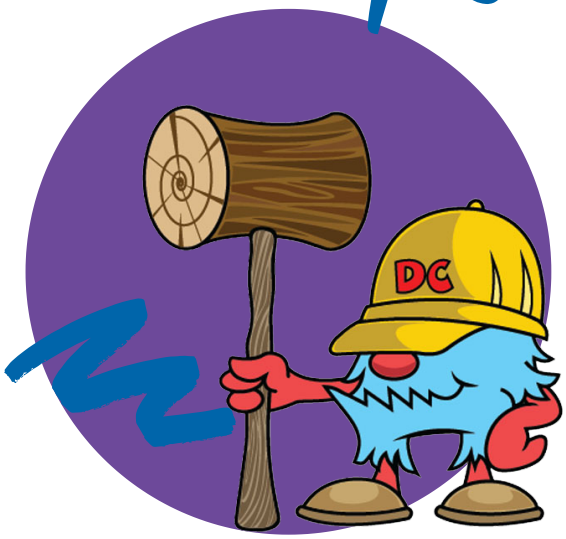

For more resources, visit:

SIS 4 TEACHERS
Strategic Intervention Solutions

mathmights.org

Match Up Equations and 10-Frames

Directions: Draw a line to match the double 10-frame with the equation that represents the same number.

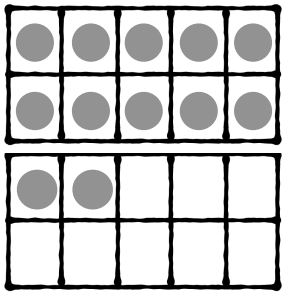

10 + 8 = 18

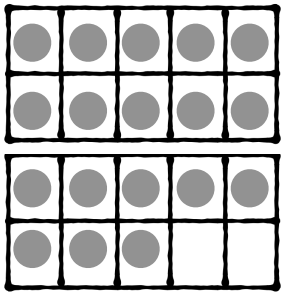

10 + 5 = 15

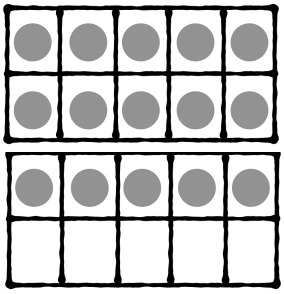

10 + 2 = 12

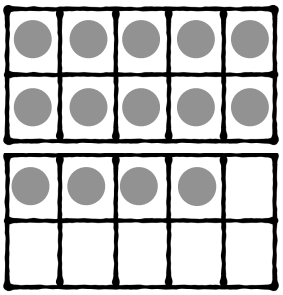

10 + 9 = 19

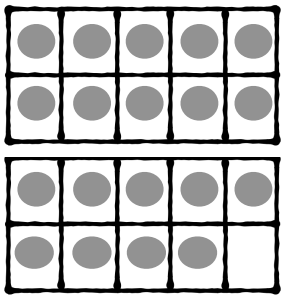

10 + 4 = 14

For more resources, visit:

mathmights.org

Connect with Us

@mathmights

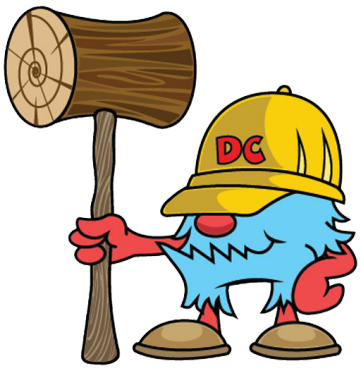

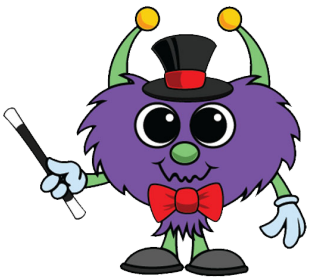

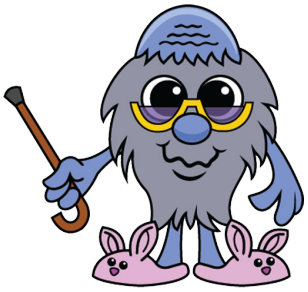

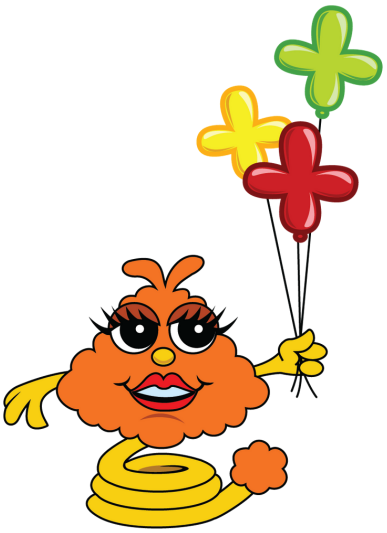