2

Find Differences Between Numbers

Episode #403

MATH MIGHTS

Extension Activities

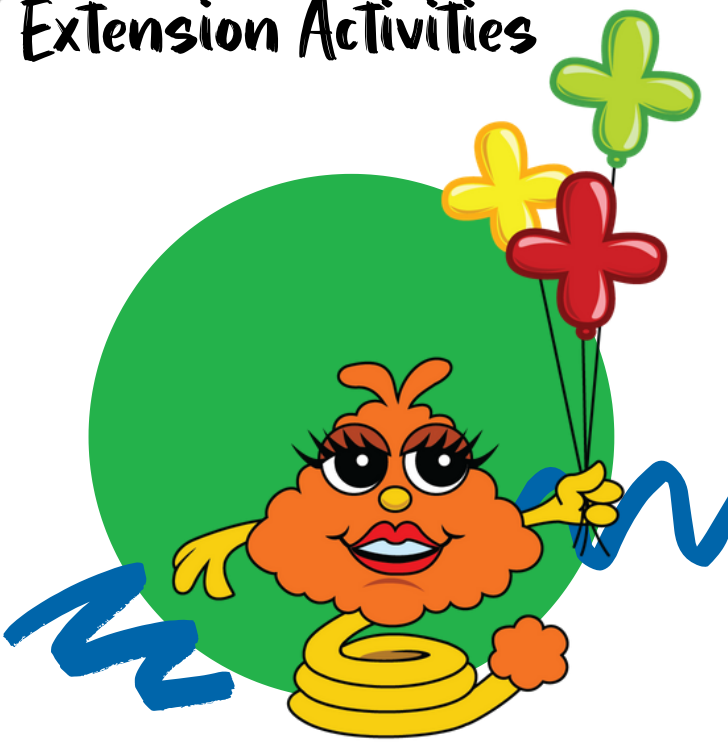

For more resources, visit:

SIS 4 TEACHERS
Strategic Intervention Solutions

mathmights.org

Differences Between Numbers

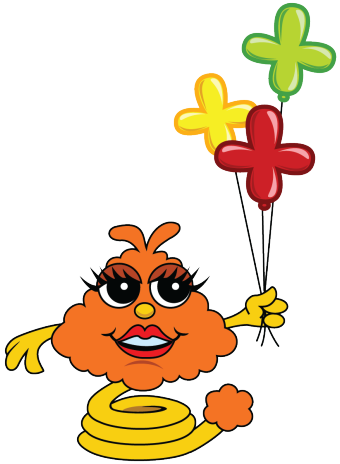

Directions:

1. Use the open number line to solve.
2. Show each jump you make and the number you land on.
3. Add the jumps to find the answer.

680 + _____ = 900

210 + _____ = 400

600 - 440 = _____

830 - 500 = _____

For more resources, visit:

mathmights.org

Connect with Us

@mathmights

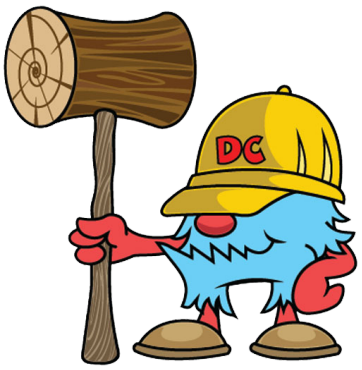

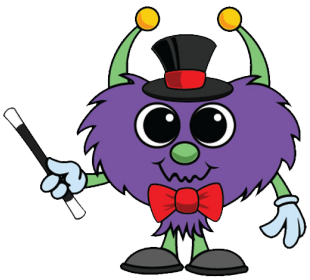

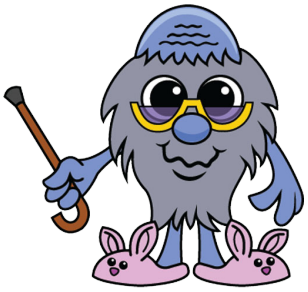

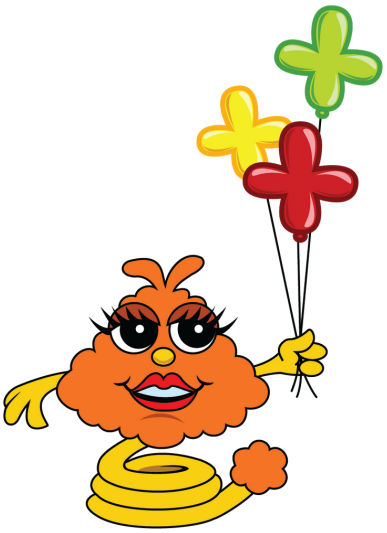