K

Compare Images and Numbers

Episode #203

MATH MIGHTS!

Extension Activities

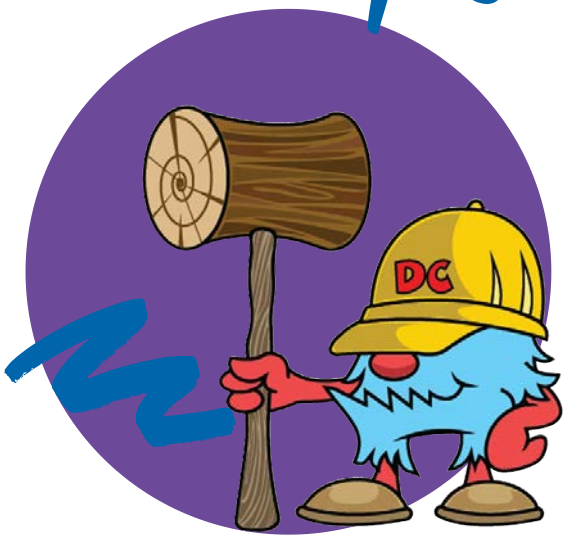

For more resources, visit:

SIS 4 TEACHERS
Strategic Intervention Solutions

mathmights.org

Which Has More?

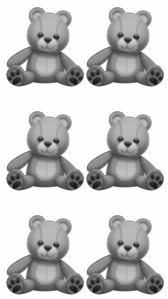

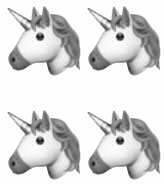

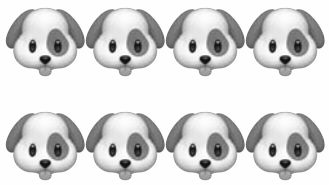

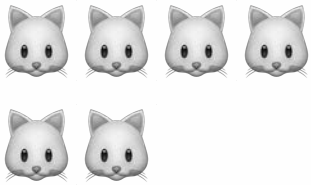

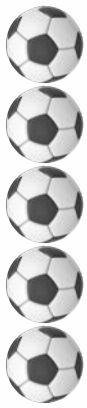

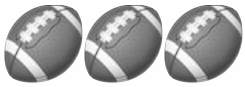

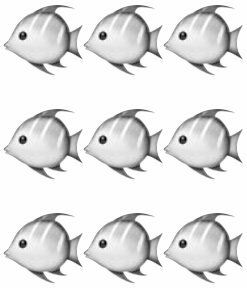

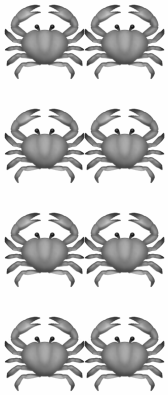

Direction: Count how many items shown in each group. Record the total underneath the group. Then circle the group of items that has more.

For more resources, visit:

mathmights.org

Connect with Us

@mathmights

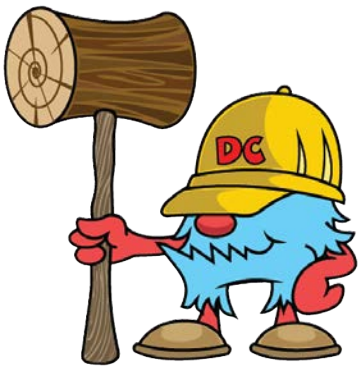

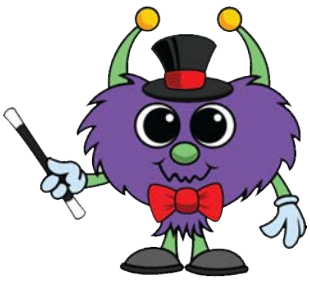

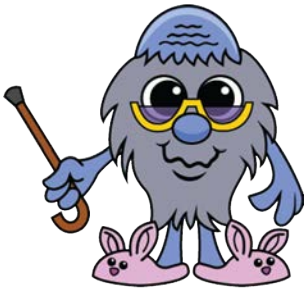

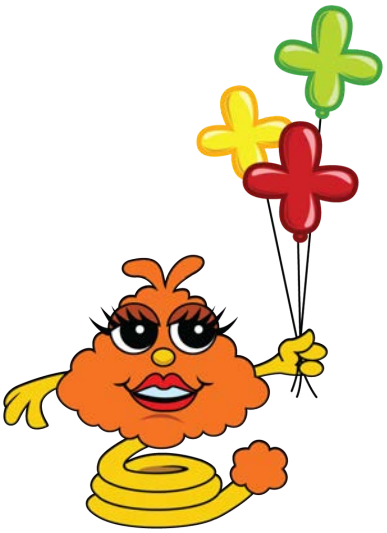