2

Line Plots

Episode #208

MATH MIGHTS!

Extension Activities

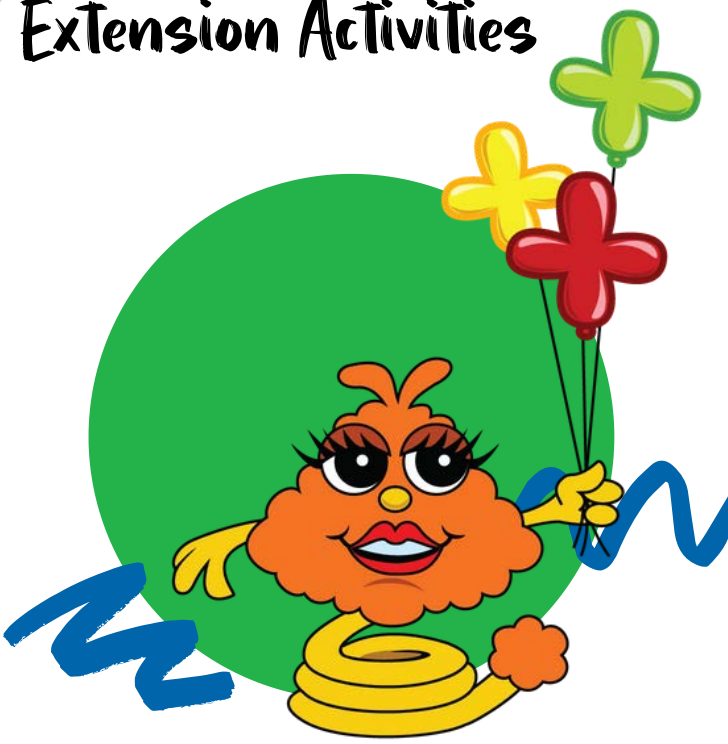

For more resources, visit:

SIS 4 TEACHERS
Strategic Intervention Solutions

mathmights.org

Create a Line Plot

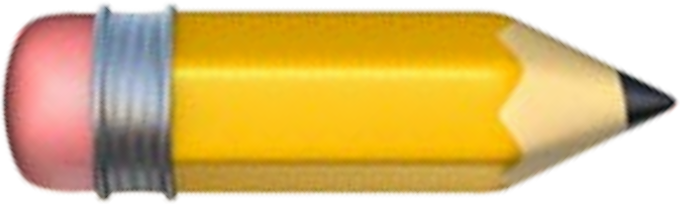

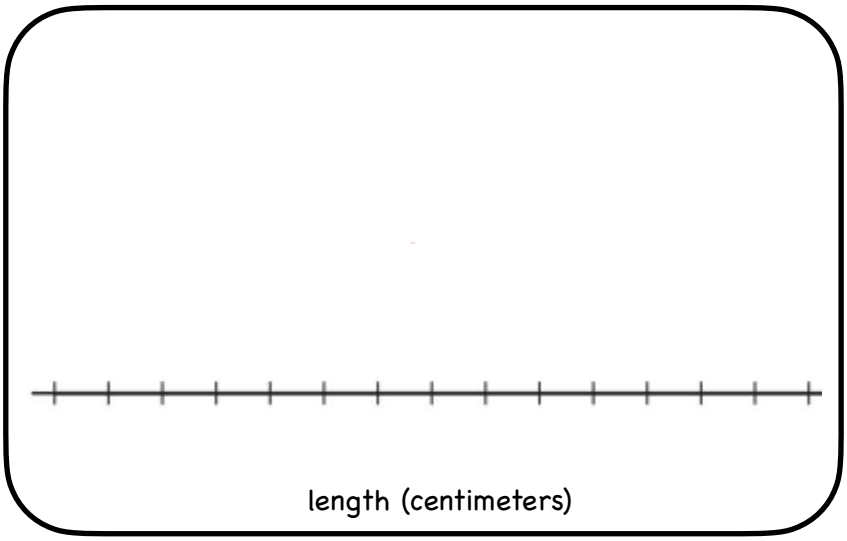

Directions: Use the data in the chart below to create a line plot to represent data. Then answer the questions below.

	pencil length (centimeters)
Andre	12
Clare	10
Diego	10
Elena	10
Han	13
Jada	12
Kiran	14
Noah	16
Priya	14
Tyler	13

Which length is the most common? _____

Which length is the least common? _____

How many more students have a pencil with the length of 10 cm than students with pencils the length of 16cm? _____

For more resources, visit:

mathmights.org

Connect with Us

@mathmights

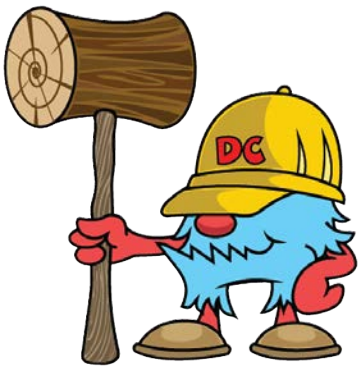

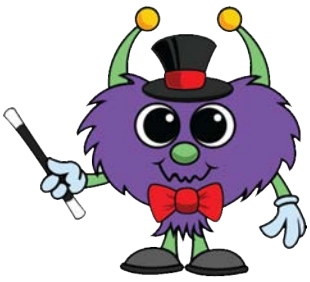

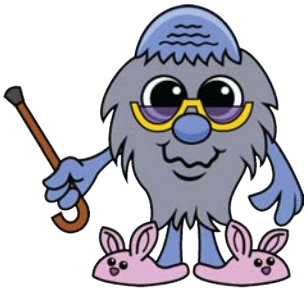

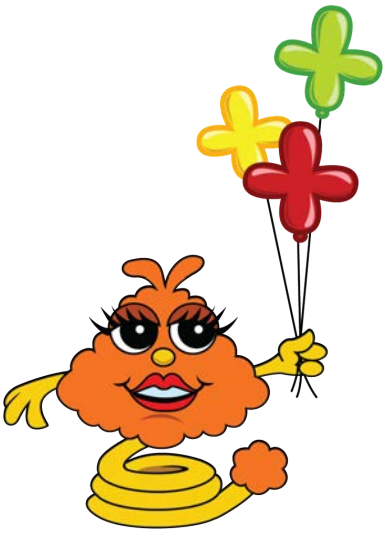